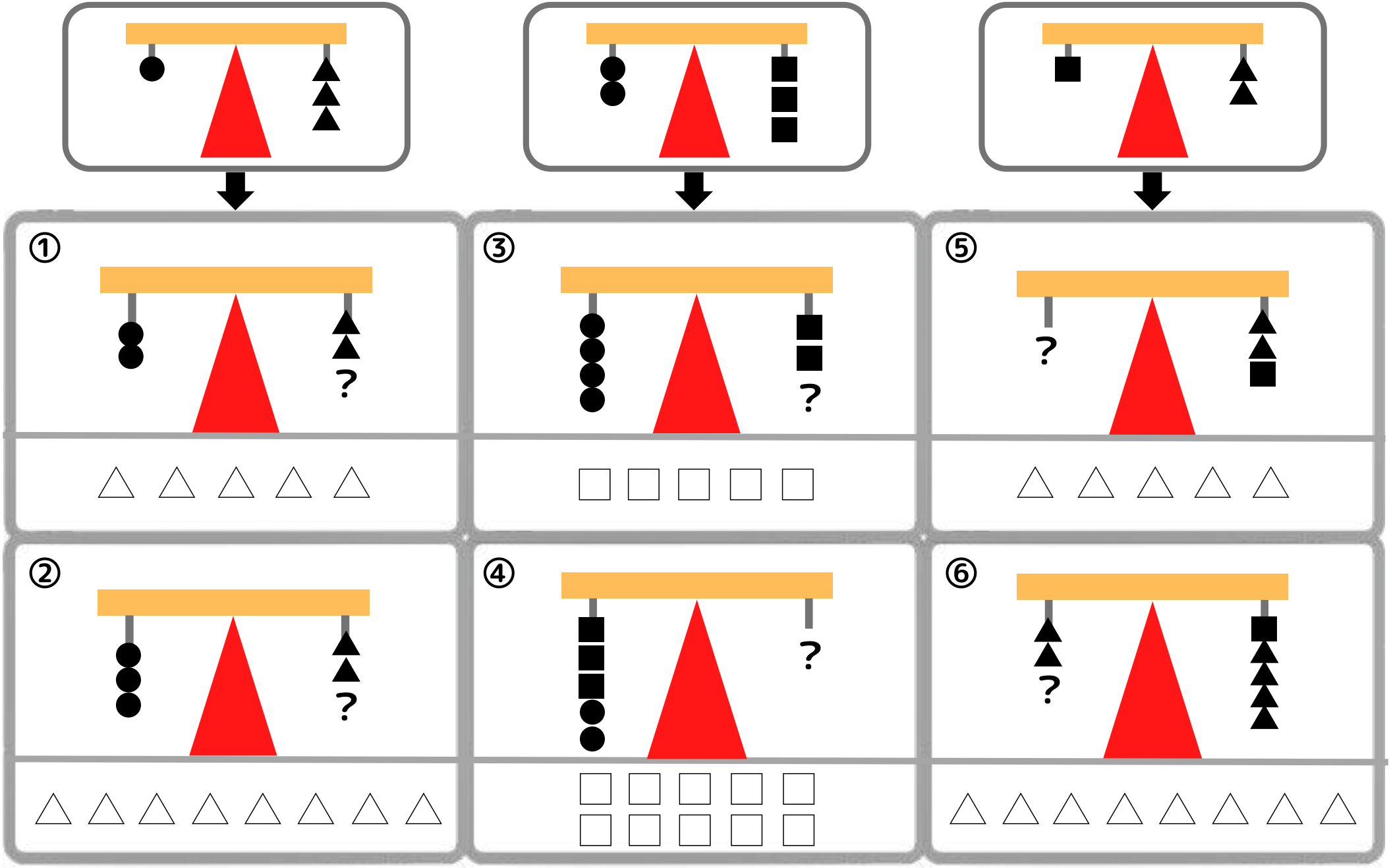

①～⑥について上の四角の中のように釣り合っている時、
下の秤を釣り合わせるには、下の形があといくつ入りますか？その数だけ色を塗りましょう。

まなびん