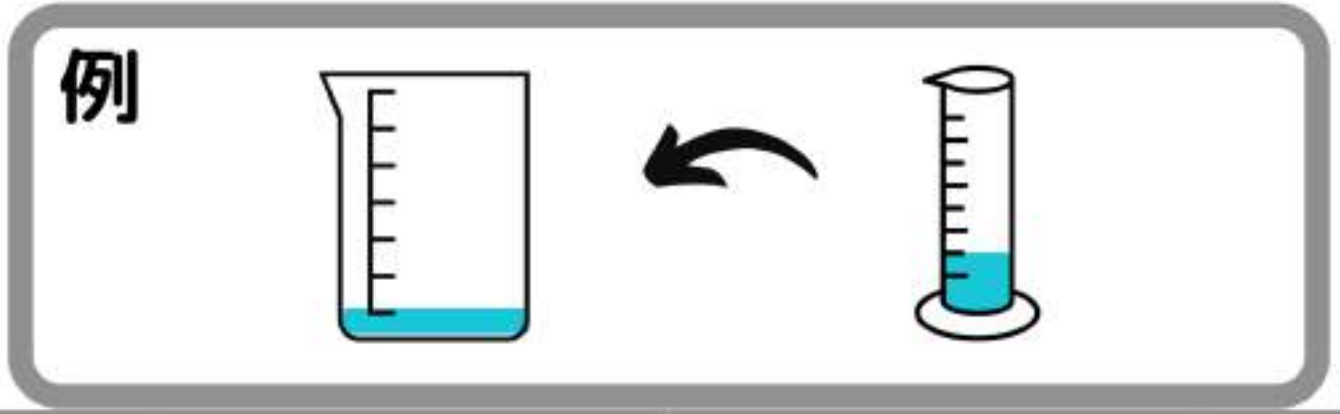

①

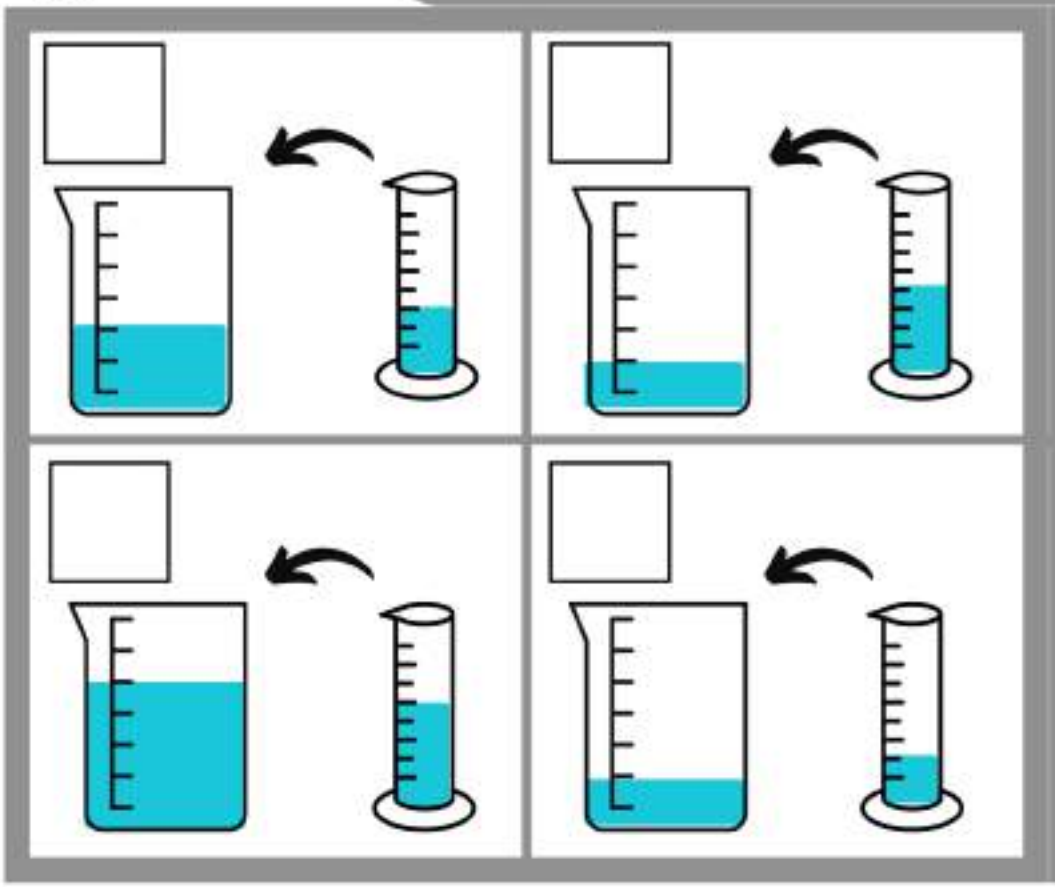

②

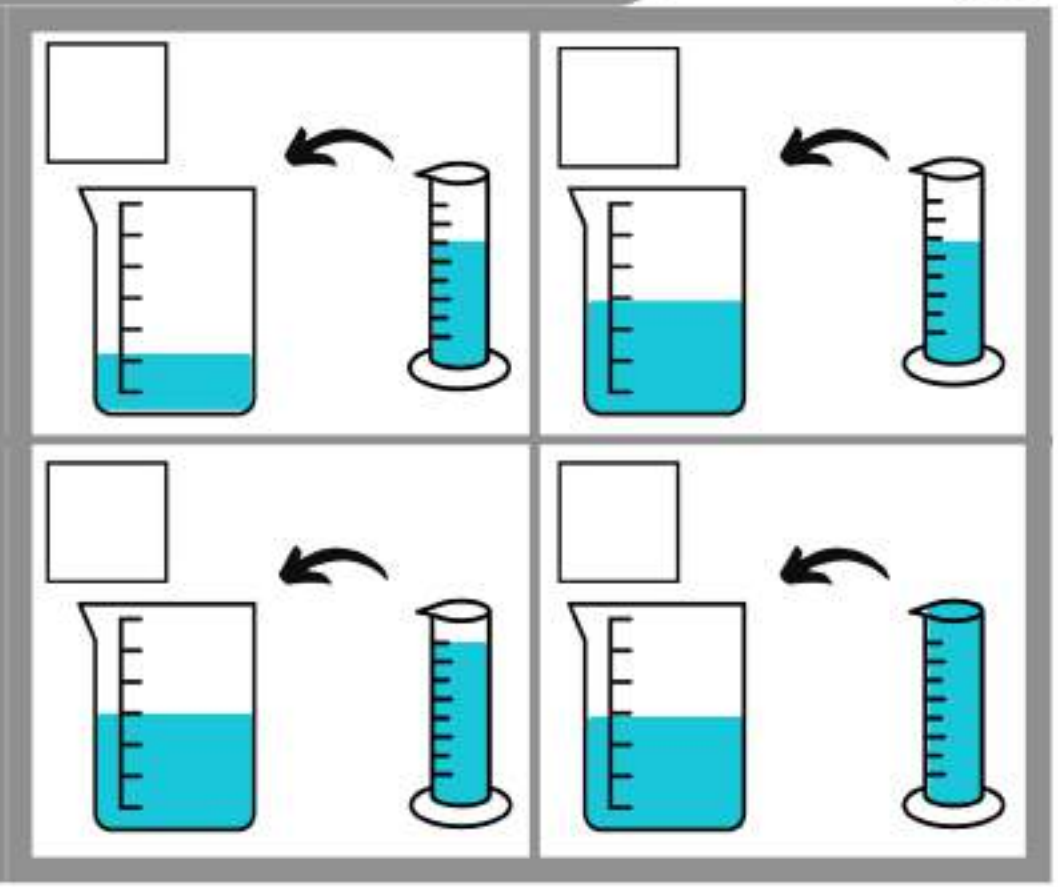

細い容器の水を太い容器に移すと、例のようになります。
①と②の絵も同じように、細い容器から太い容器へ水を移すとどうなりますか。
正しいものの□に○をつけましょう。

まなびん